Name _____

Enrichment
1-1

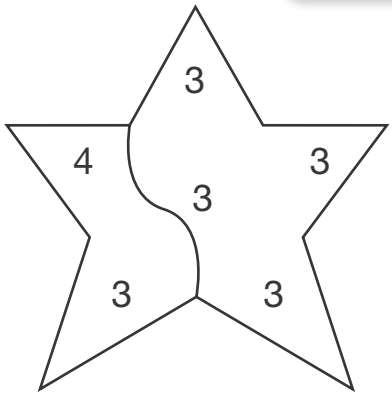

Separate the Shapes

Draw one line to separate the numbers. The sum of the numbers in one part must be equal to the product of the numbers in the other part. Then write an addition and a multiplication sentence to show the number in each part. An example has been done for you.

$3 + 3 + 3 + 3 = 12$
$4 \times 3 = 12$

1.

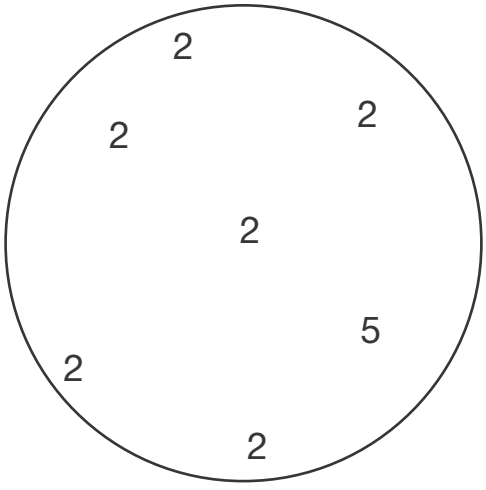

_____

_____

2.

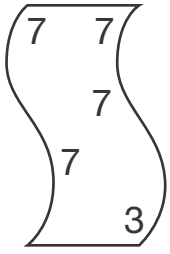

_____

_____

3.

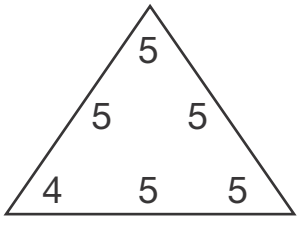

_____

_____

4.

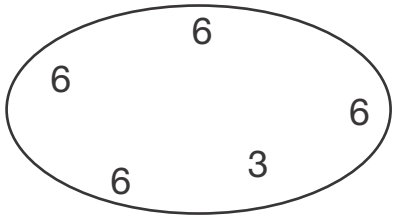

_____

_____

Copyright © Pearson Education, Inc., or its affiliates. All Rights Reserved.